NAWABEGH AL-RIYADH INTERNATIONAL SCHOOL

مدارس نوابغ الرياض العالمية

1st Semester (2024-2025)

Math Revision

KG-2

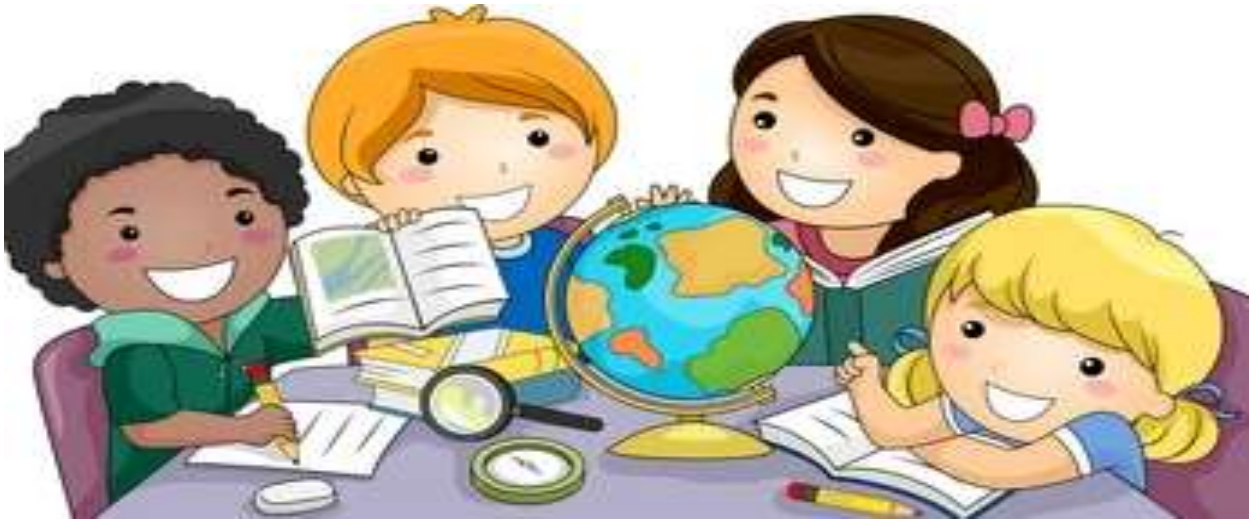

Name: ----------

Class:KG-2 -------

Date: ------/12/2024

Q1: Write the forward counting (1 – 15).

Q2:

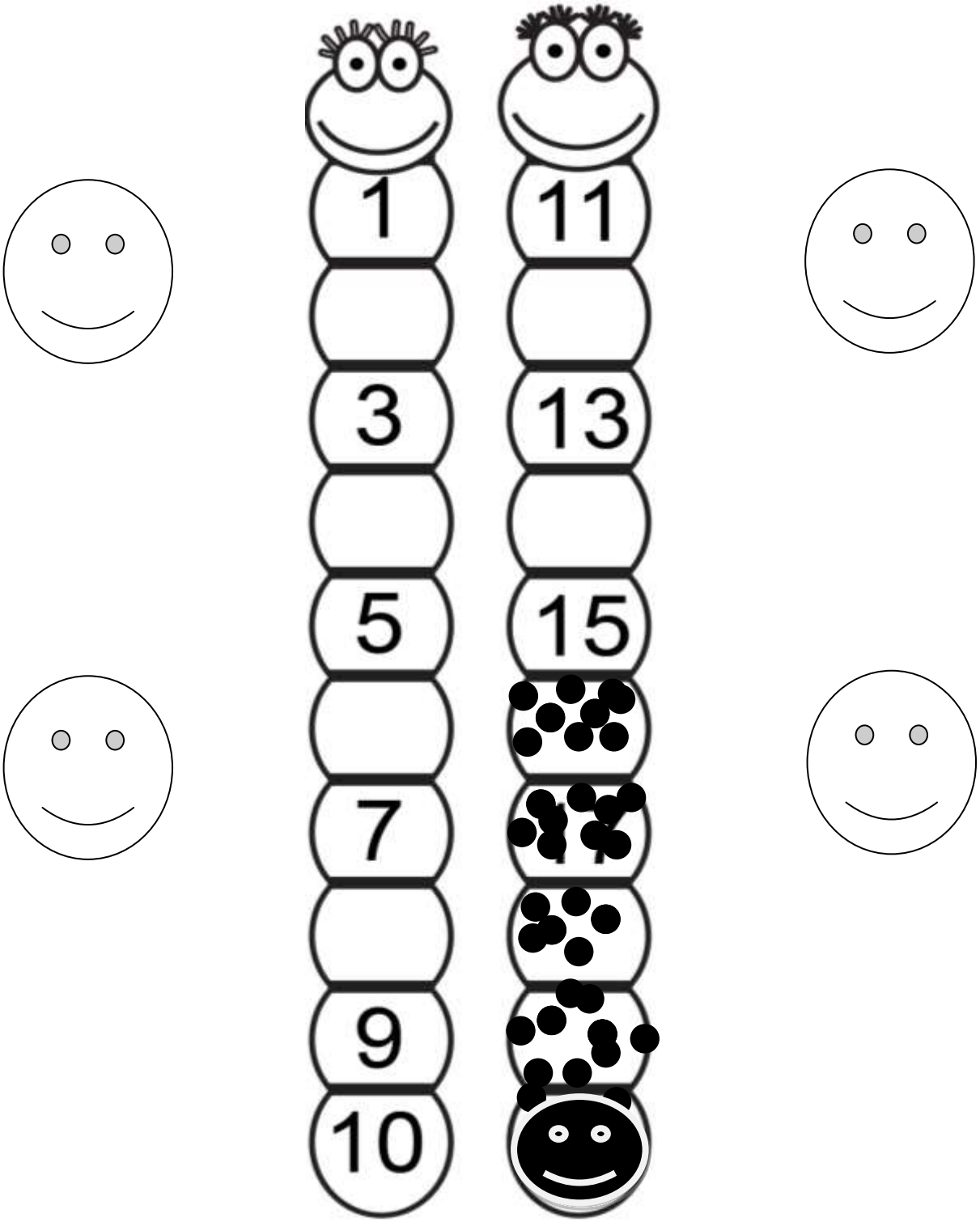

Write the missing numbers (1 – 15).

Q3:

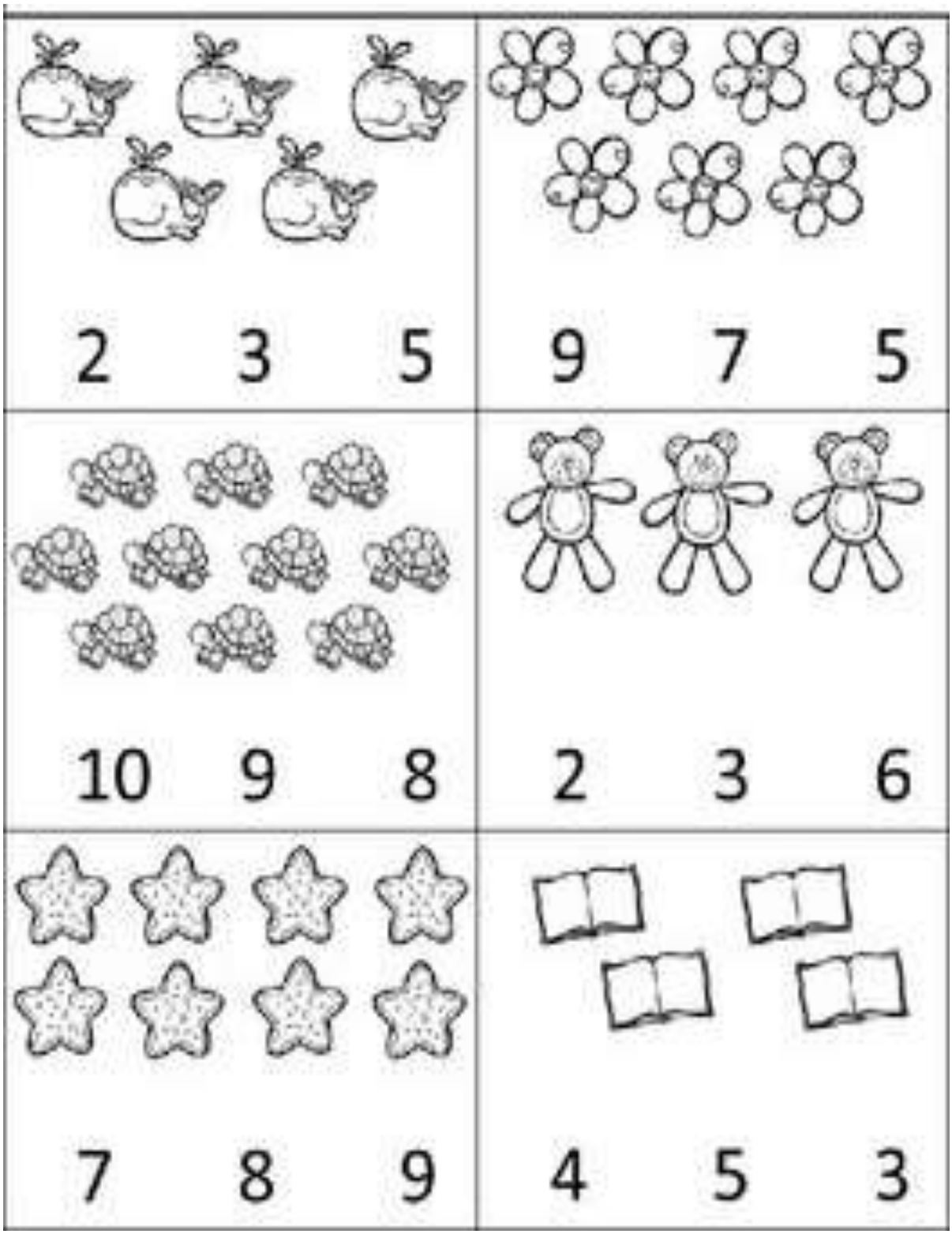

Count and Circle the correct answer.

Q4:

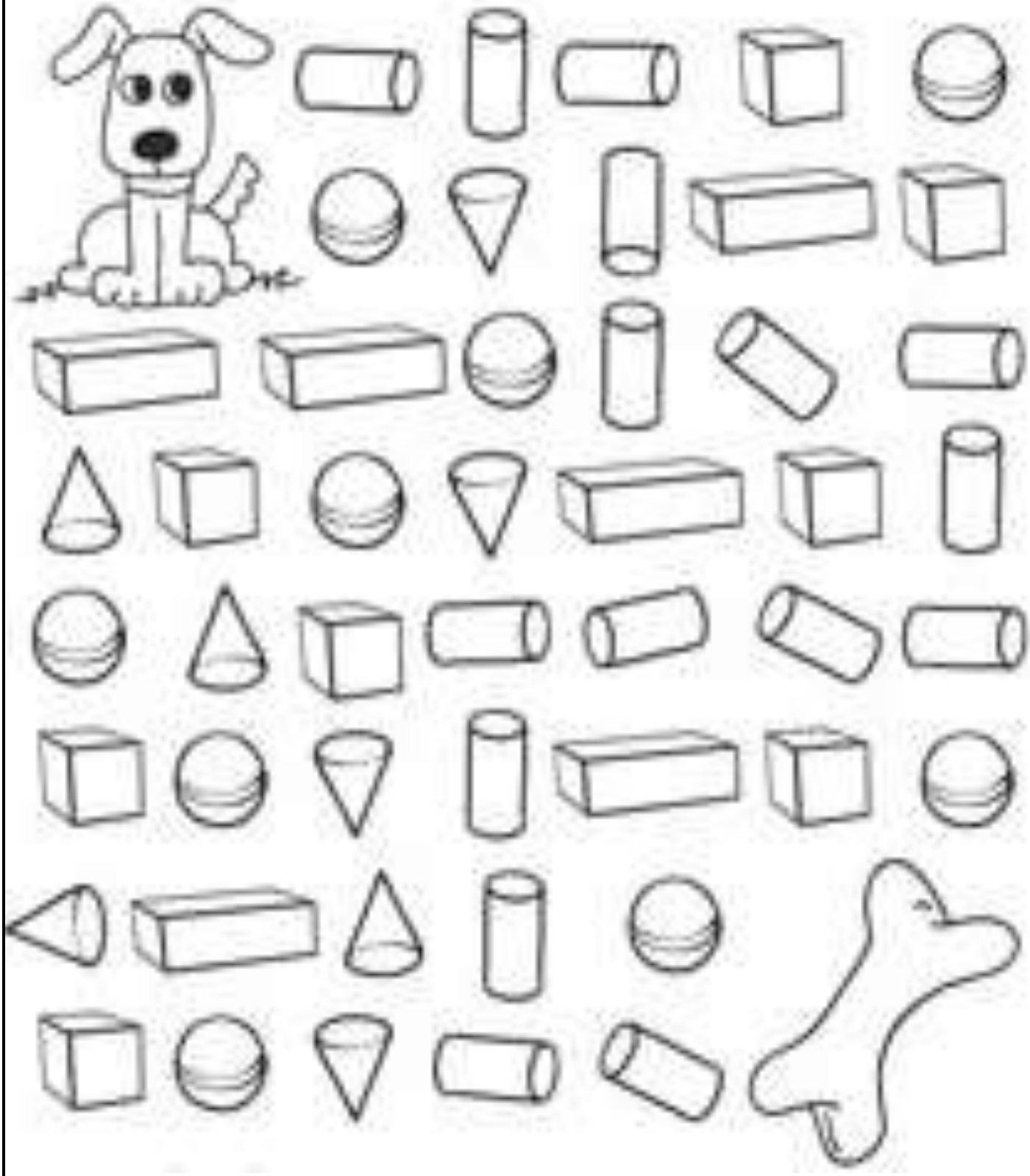

Color the cylinders to help dog find his way to the bone.

Q5:

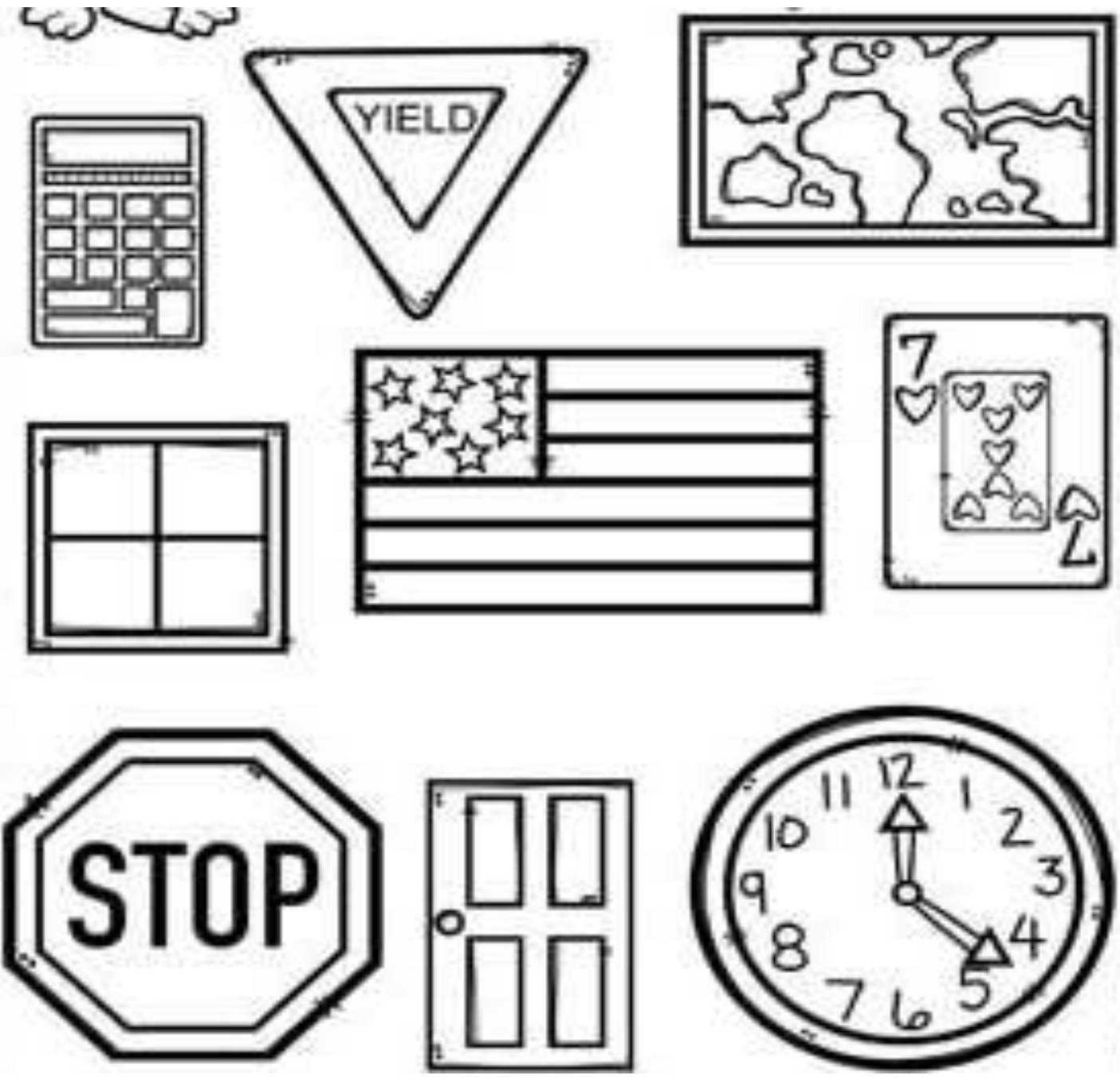

Draw a circle around all the things that shaped like a rectangle.

Q6:

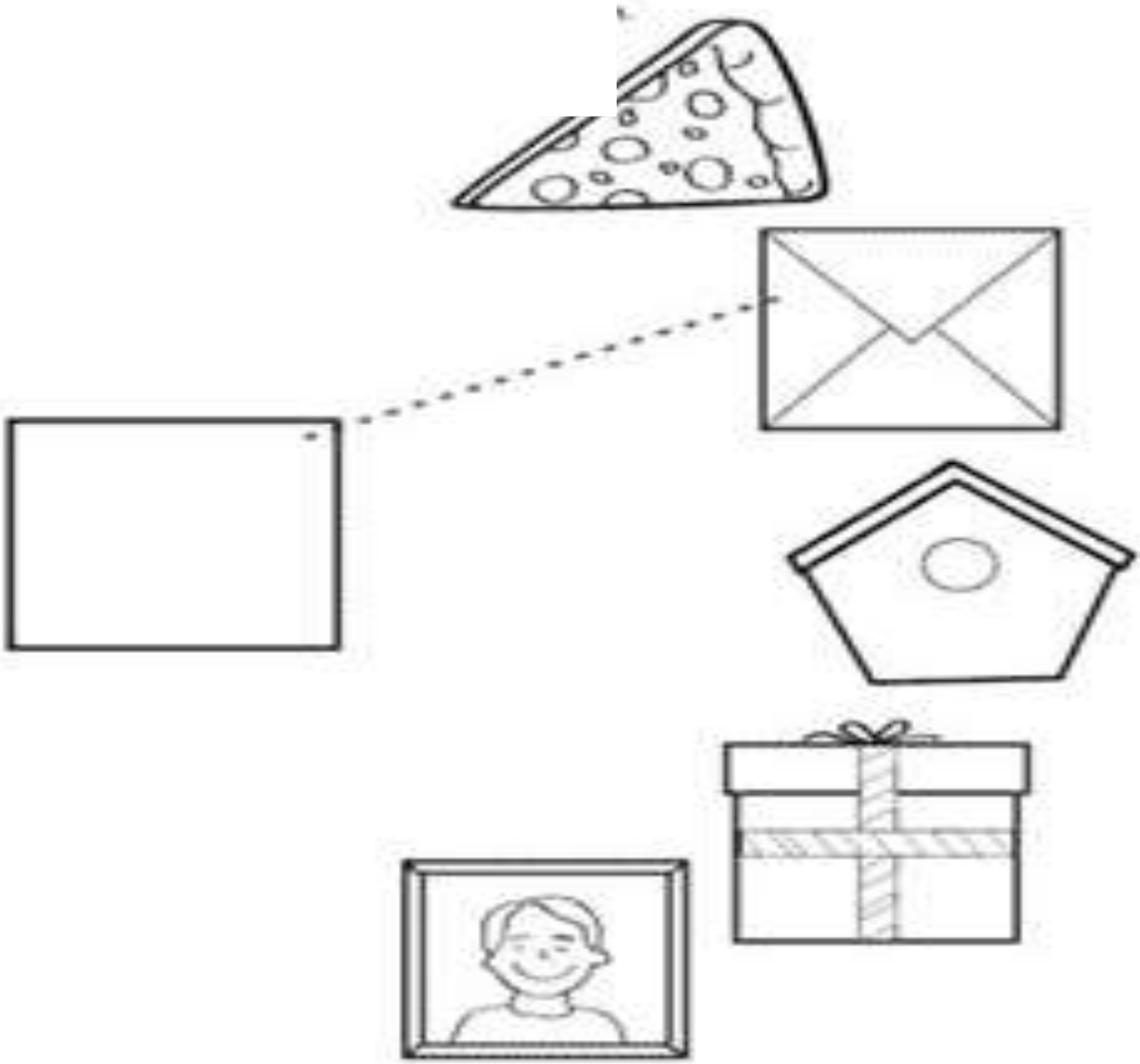

Match the shape to the object with a pencil. Color all the square objects.

Q7:

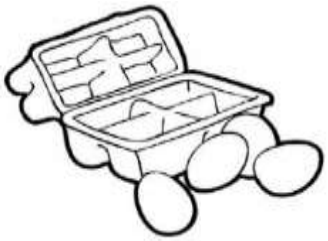

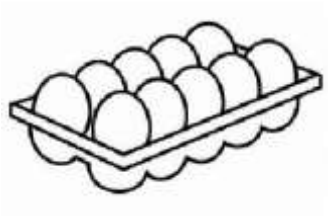

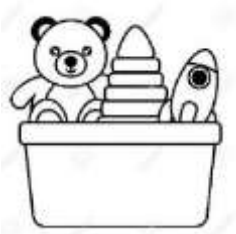

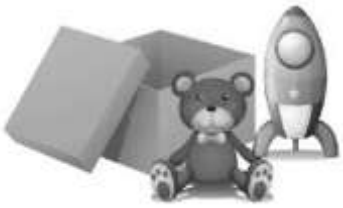

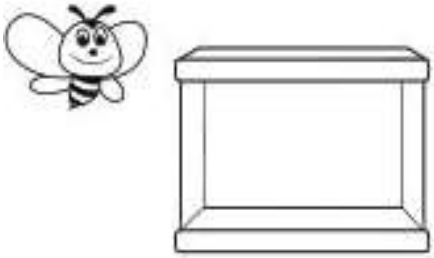

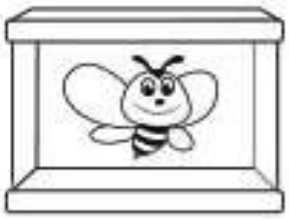

Draw a circle around the pictures that show the things outside.

Q8:

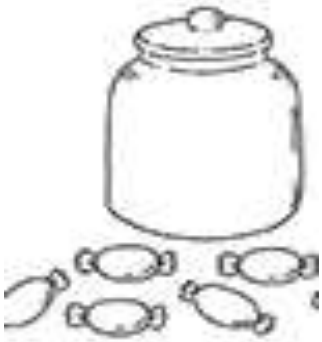

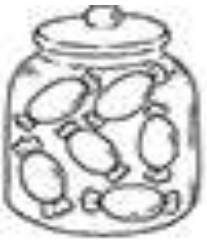

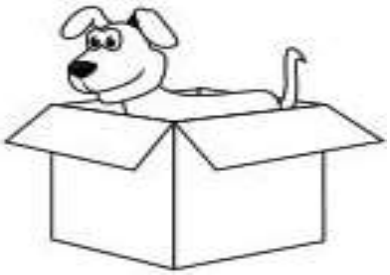

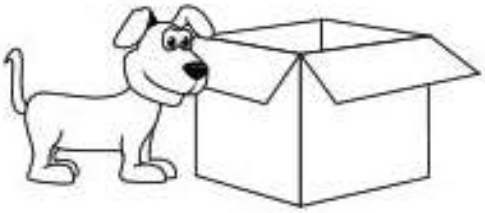

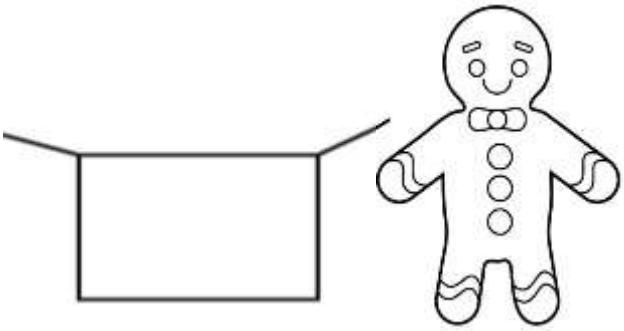

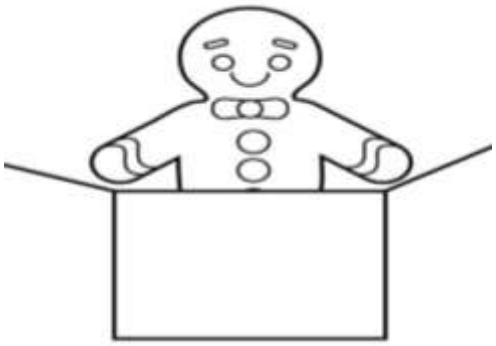

Draw a circle around the pictures that show the things inside.

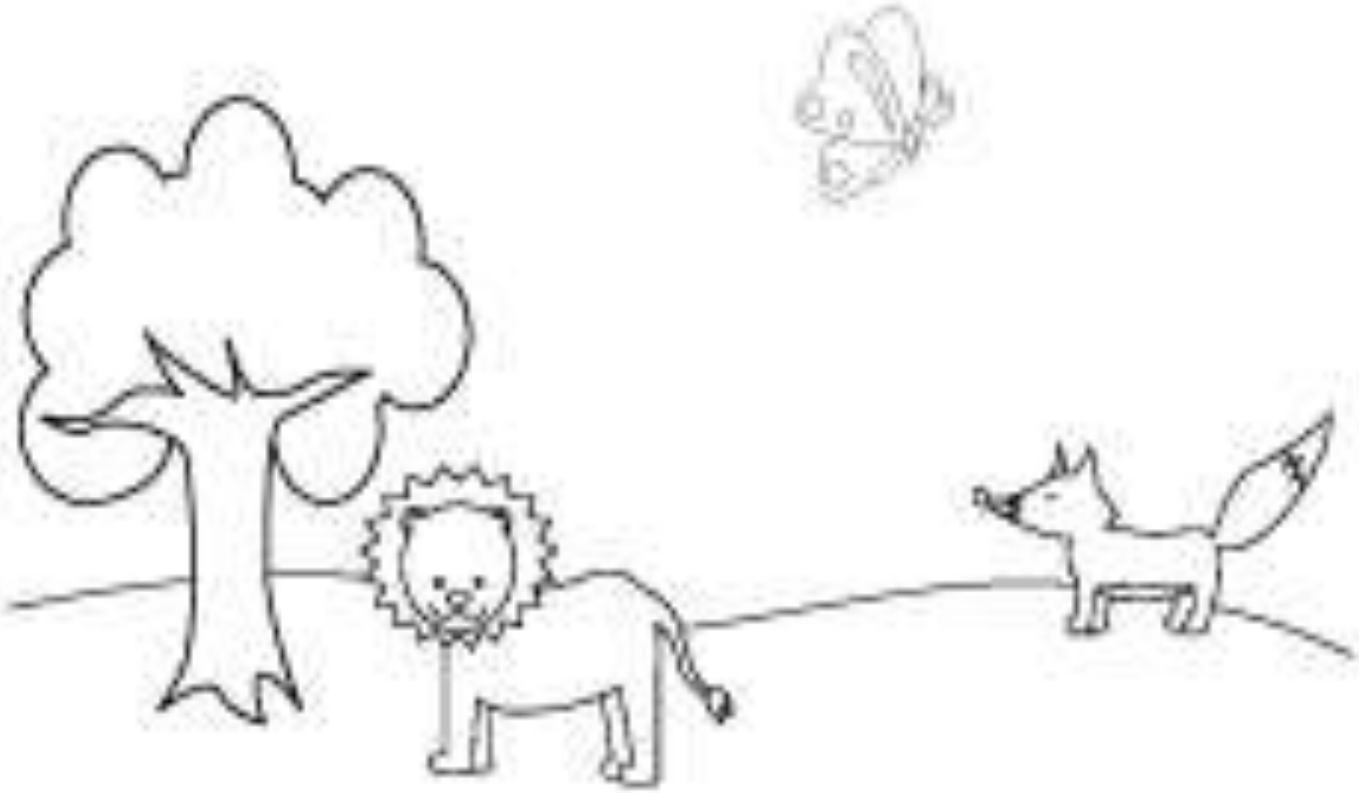

<u>Q9: Circle the animal that next to the tree. Draw an X on the animal that far away from tree.</u>

Q10:

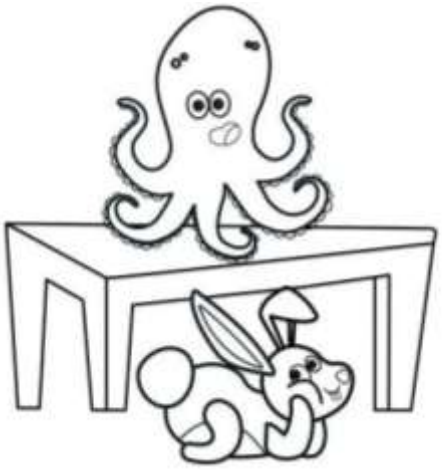

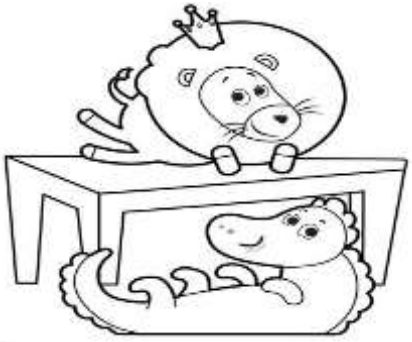

Color the animals that are above the table.

11:

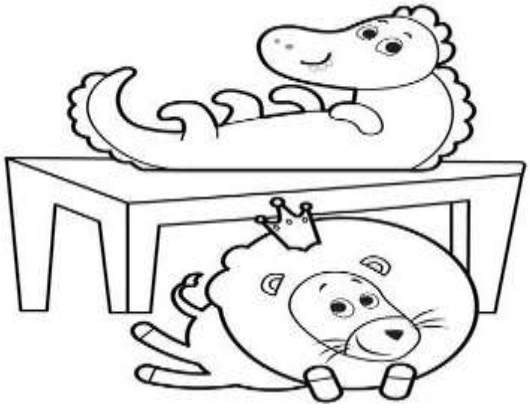

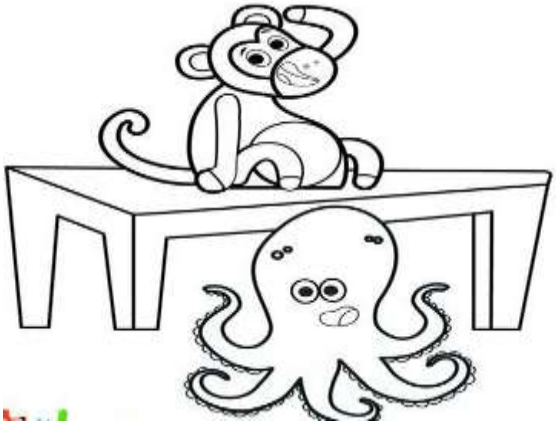

Color the animals that are below the table.