NAWABEGH AL-RIYADH INTERNATIONAL SCHOOL

مدارس نوابغ الرياض العالمية

1st Semester (2022-2023)

1st Final Math Revision Worksheet

KG-2 (INT)

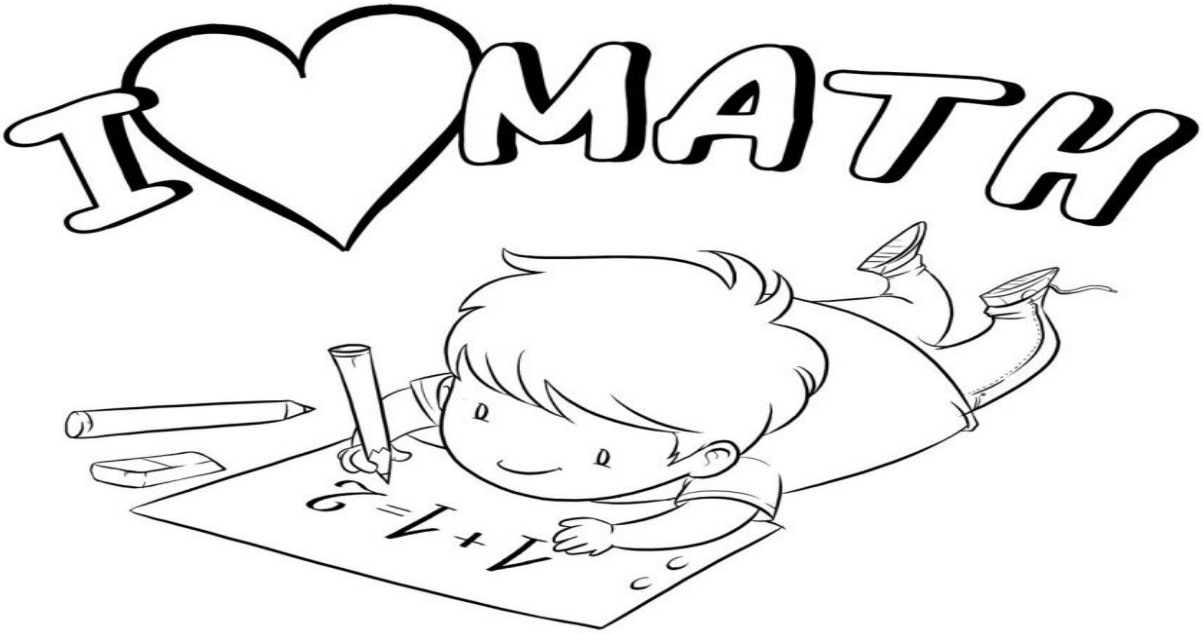

NAME: ….....

CLASS: 2 /

1.Write the numbers 1 to 15.

2.

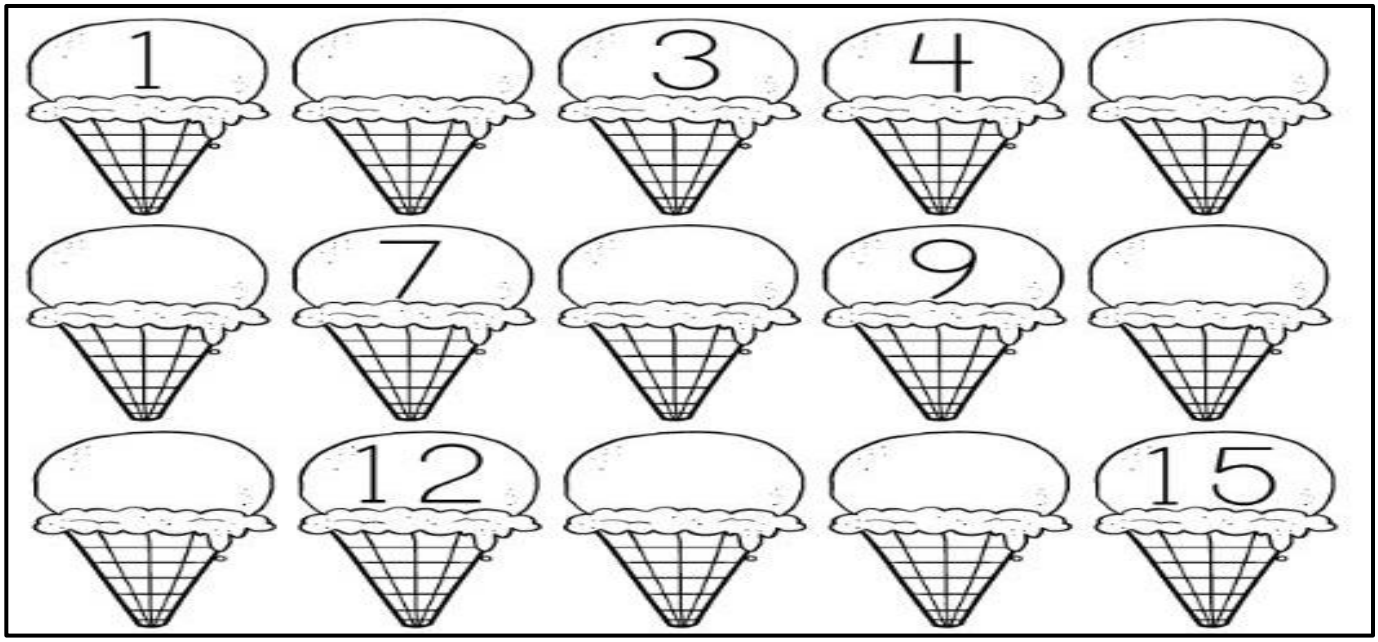

Write the missing numbers.

3.Draw circles for the given numbers.

6	
4	
5	
8	
2	

4.Count and match.

4	
5	
2	
3	
7	

5.Count and write the correct number.

6.What comes before?

	5
	3
	8
	10
	2
	7
	4
	9

7.Write the backward counting (10 -1).

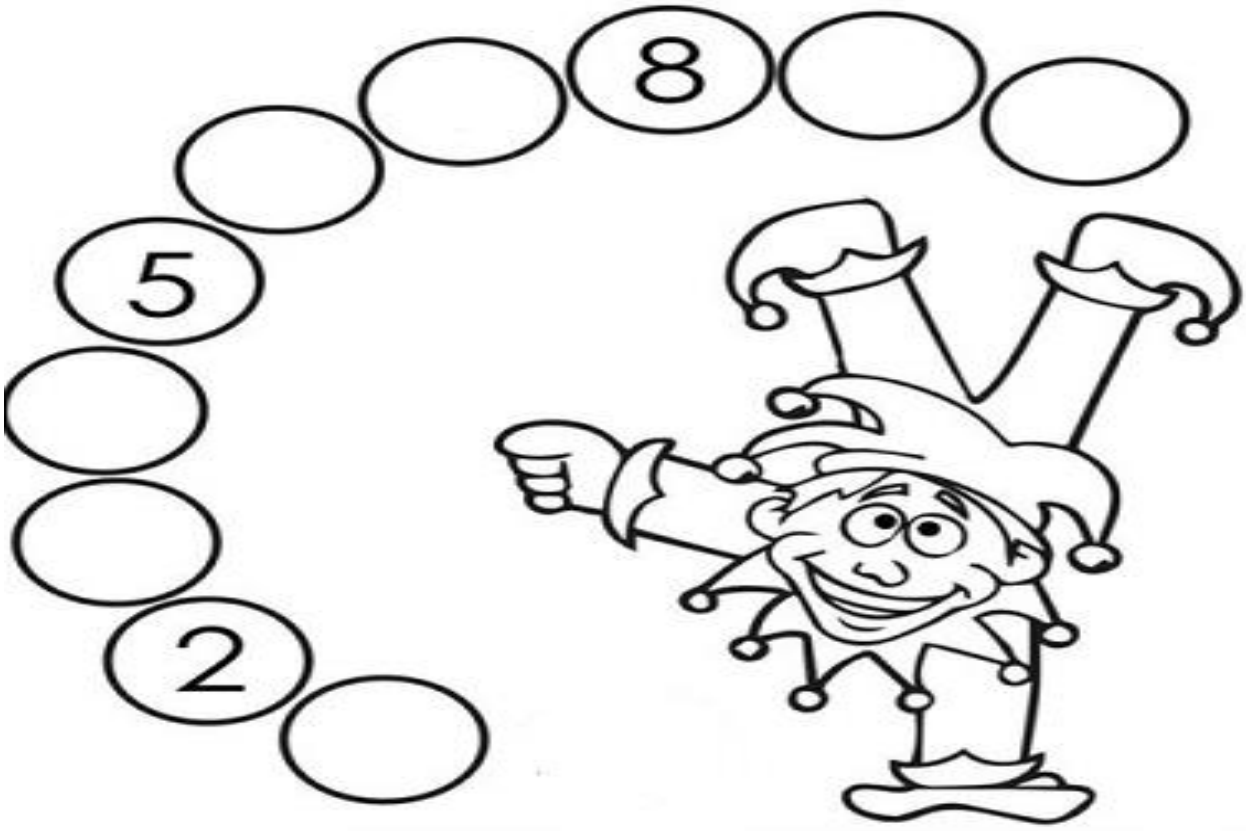

Best Of Luck!

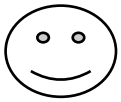