NAWABEGH AL-RIYADH INTERNATIONAL SCHOOL

مدارس نوابغ الرياض العالمية

2nd Semester (2021-2022)

Social Studies Revision Worksheet

KG-2(Reg.)

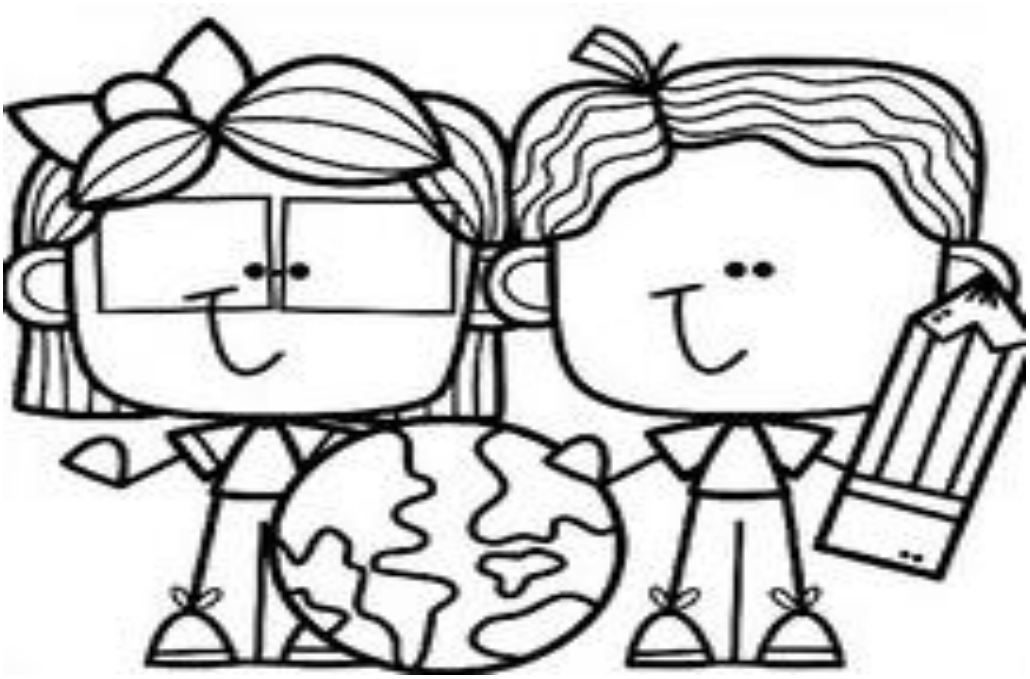

Name:……..

Class: ……..

Q1.

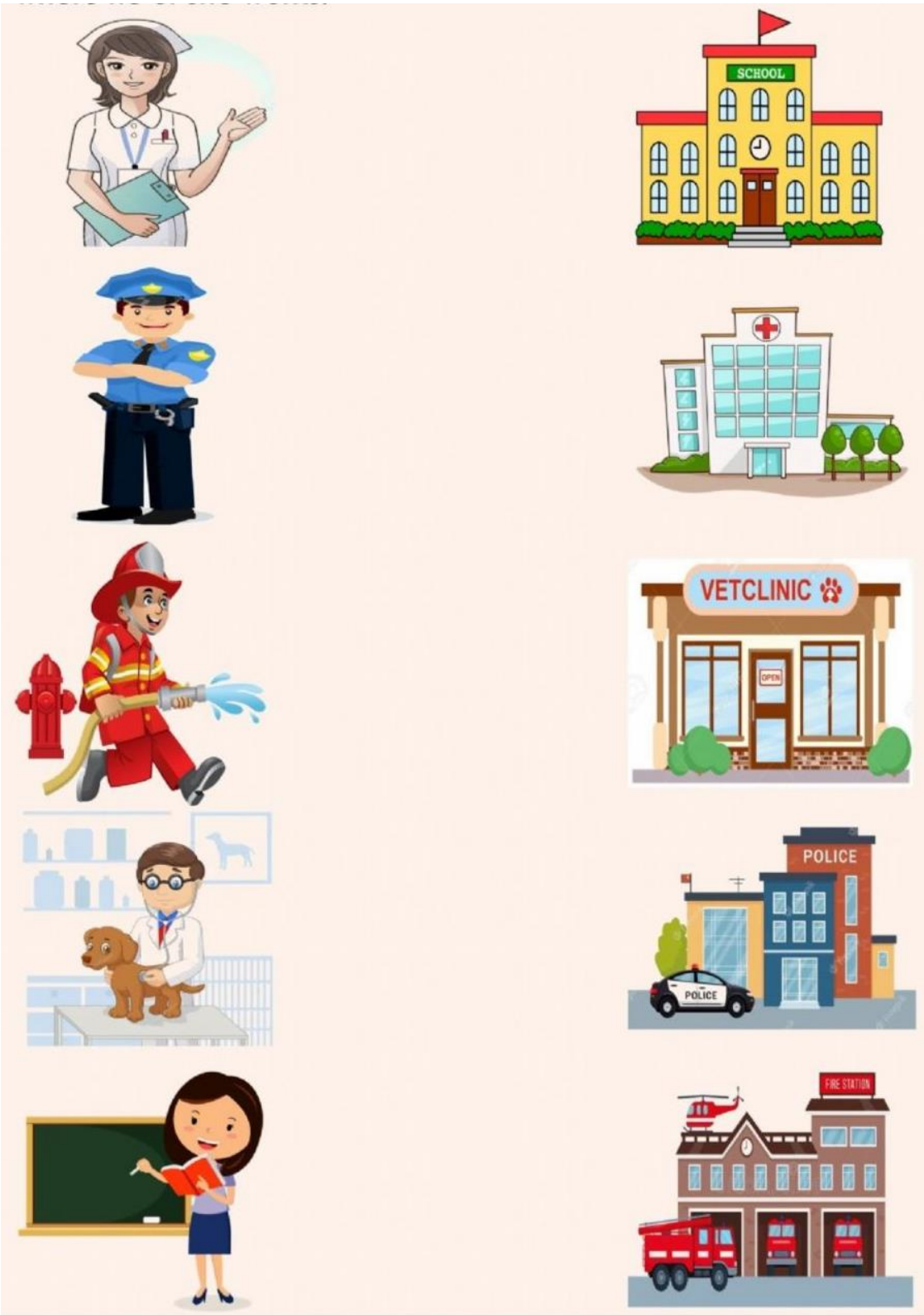

Match the community helpers to their work place.

Q2. Circle the picture that suits the word.

Doctor	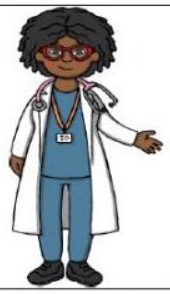	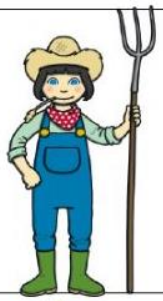
Police Officer	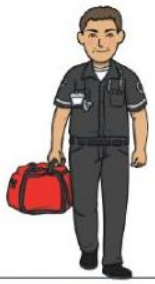	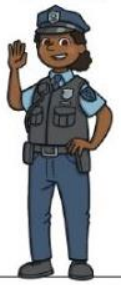
Garbage Collector	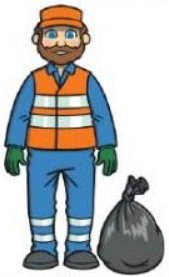	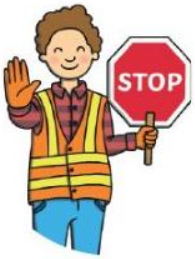
Firefighter	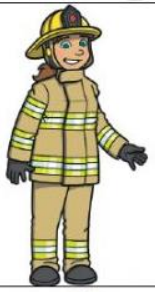	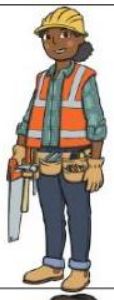
Veterinarian	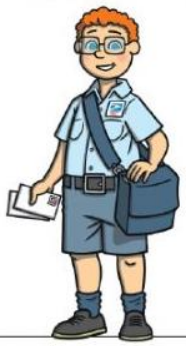	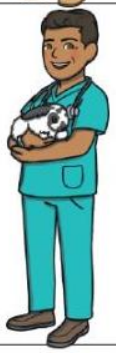

Q3.

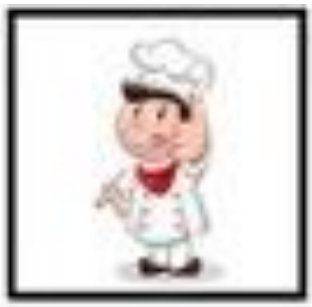

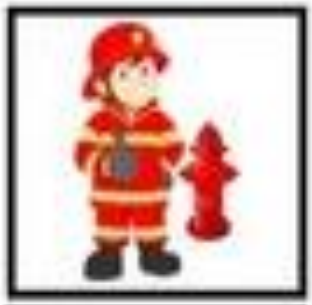

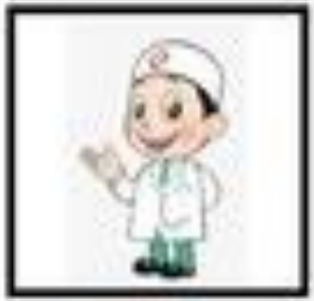

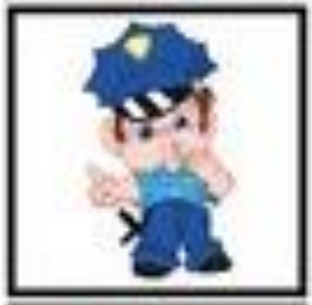

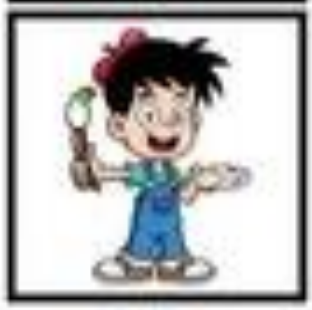

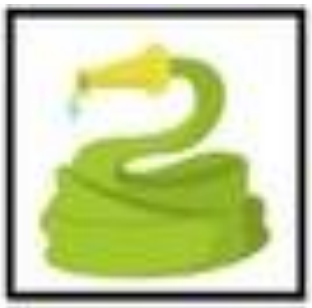

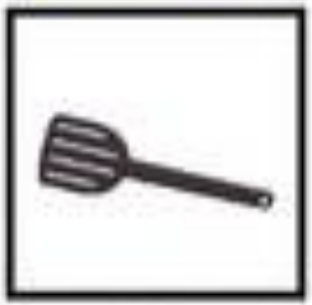

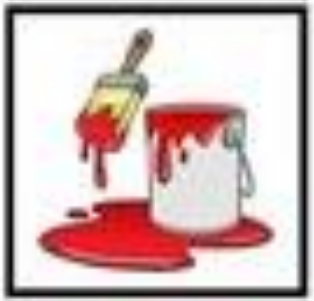

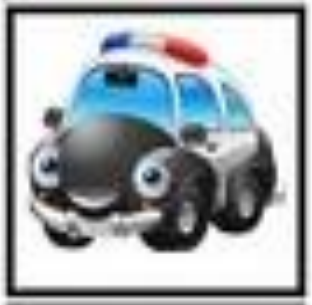

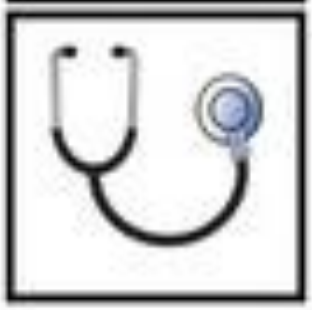

Match community helpers to their tools.

Q4.

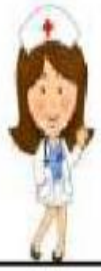

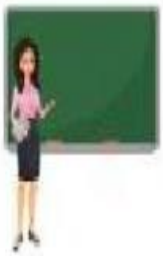

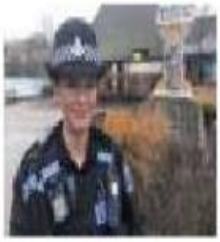

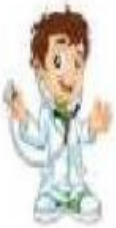

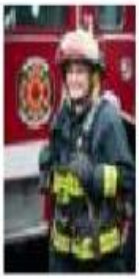

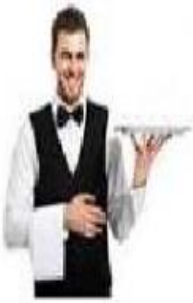

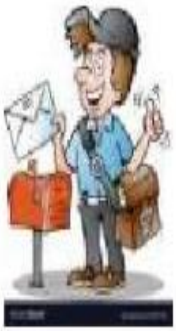

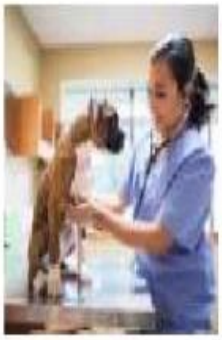

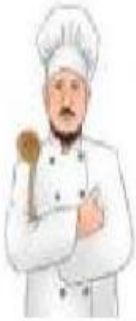

Write the names of our helpers under the correct pictures.

teacher | postman | waiter | nurse | vet | police officer

fire fighter | doctor | chef

Q5. Write the names of vehicles under the correct picture.

ship	train	motorcycle
helicopter	lorry	bus
aeroplane	car	bicycle

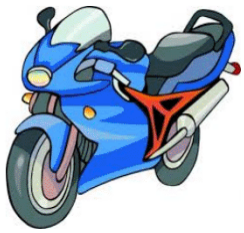	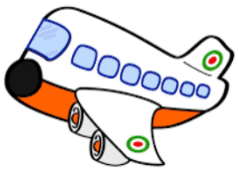	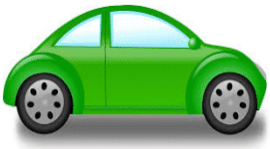
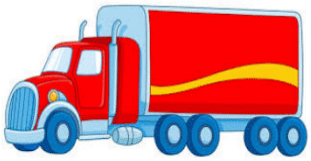	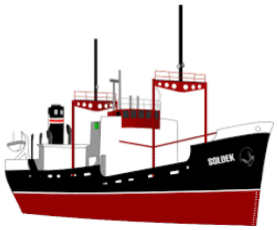	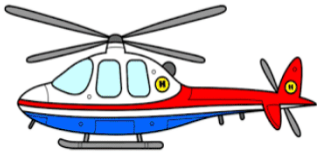
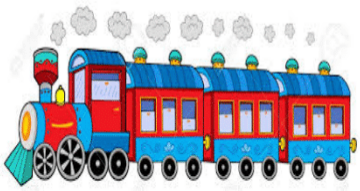	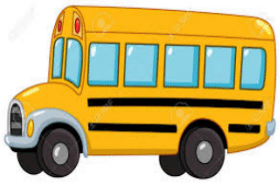	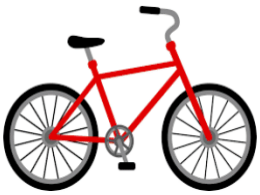

Q6.

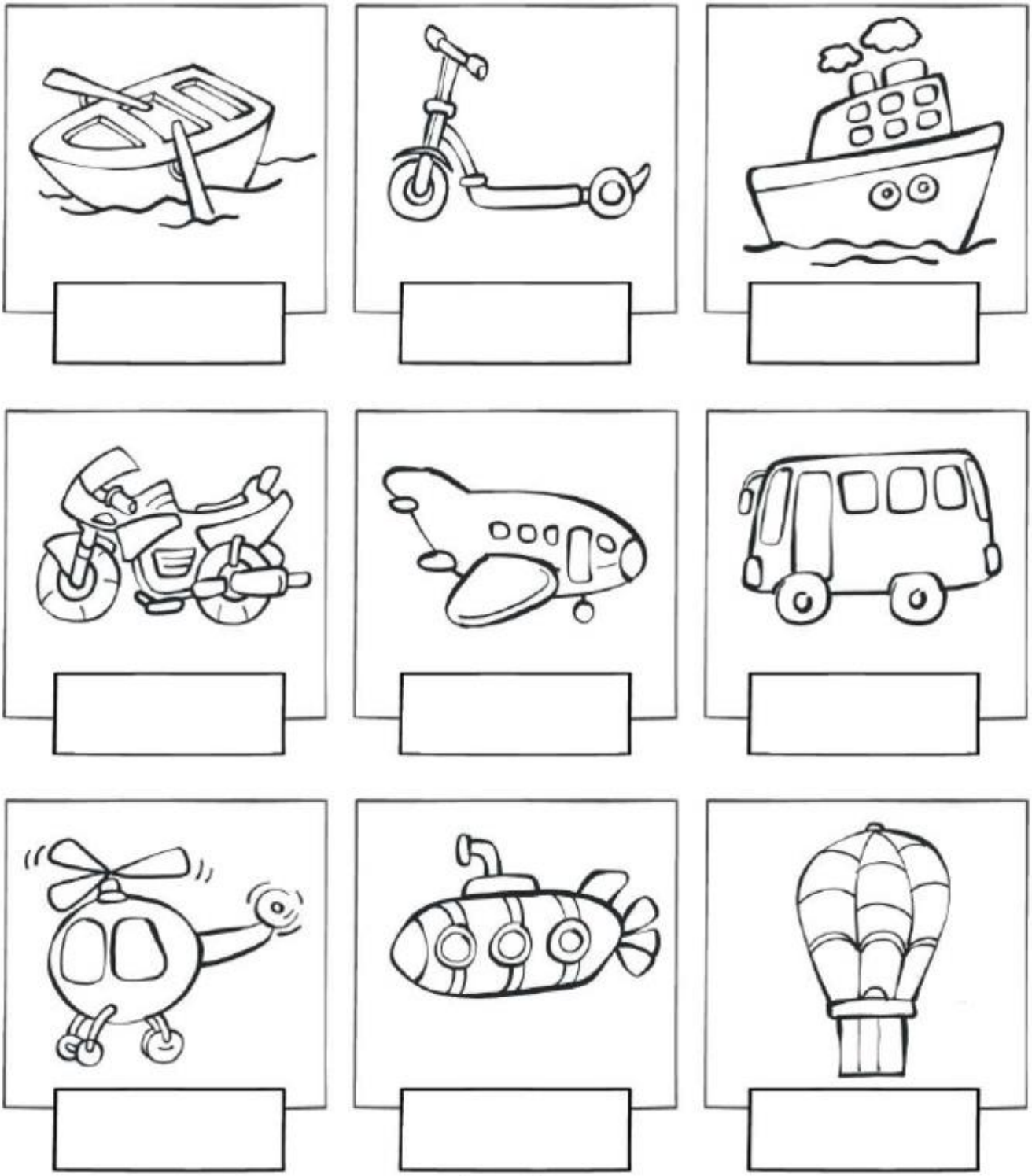

Write air ,water ,land under the picture showing where they move.

Q7.

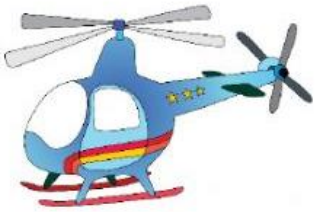

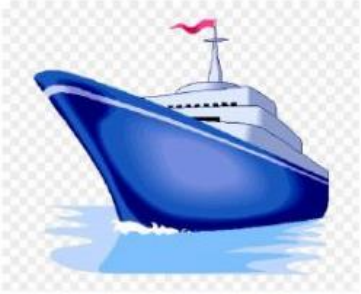

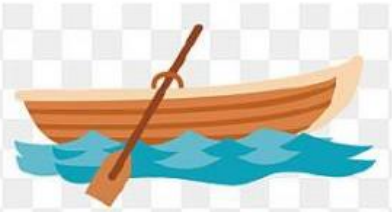

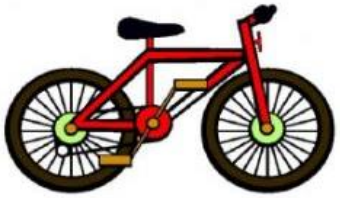

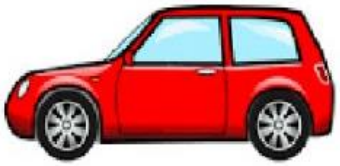

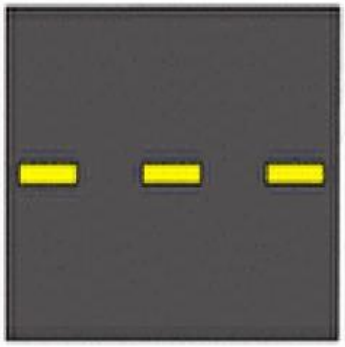

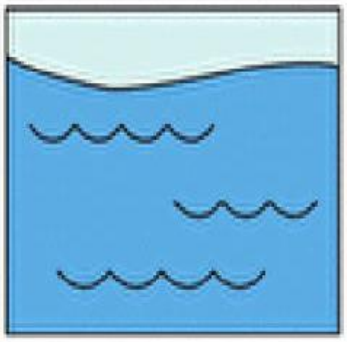

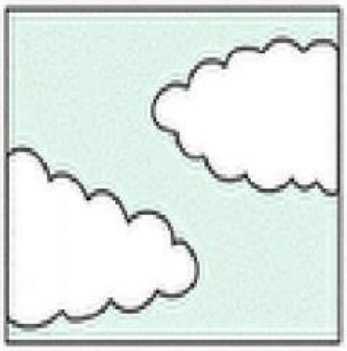

Match the vehicles where they move.

Q8.

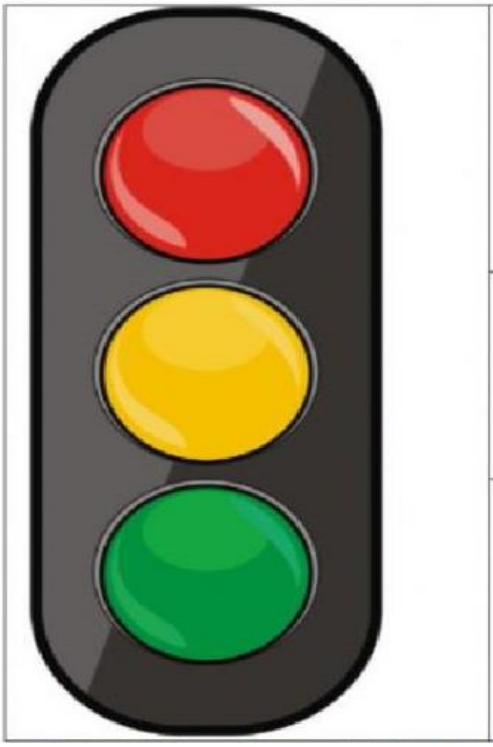

What does the traffic light refer to, write it next to the lights.

Go

STOP

SLOW

Q9. Oral.

Q1. Name the two fastest means of transportation.

Q2. Name two means of land transportation.

Q3.Name two means of water transportation.

Q4.Name two means of air transportation.

Q5. Name any four helpers who help us in daily work.

Q6. Name two objects used by a teacher.