NAWABEGH AL-RIYADH INTERNATIONAL SCHOOL

مدارس نوابغ الرياض العالمية

2nd Semester (2024-2025)

Math Revision

KG-2

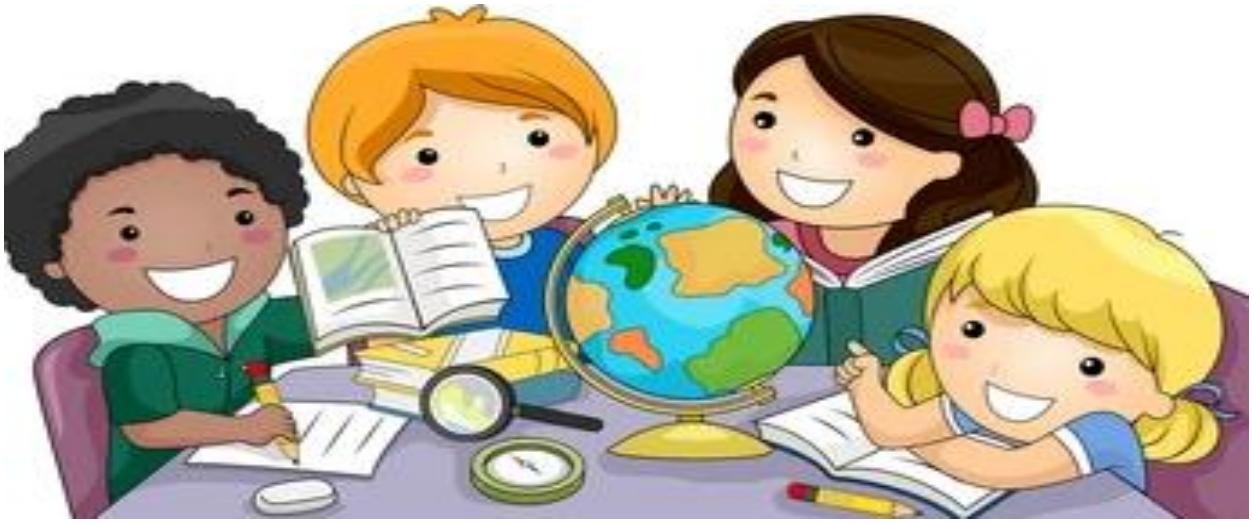

Name: ----------

Class:KG-2 -------

Date: ------/2/2025

Q1: Write the forward counting (1 – 19).

Q2:

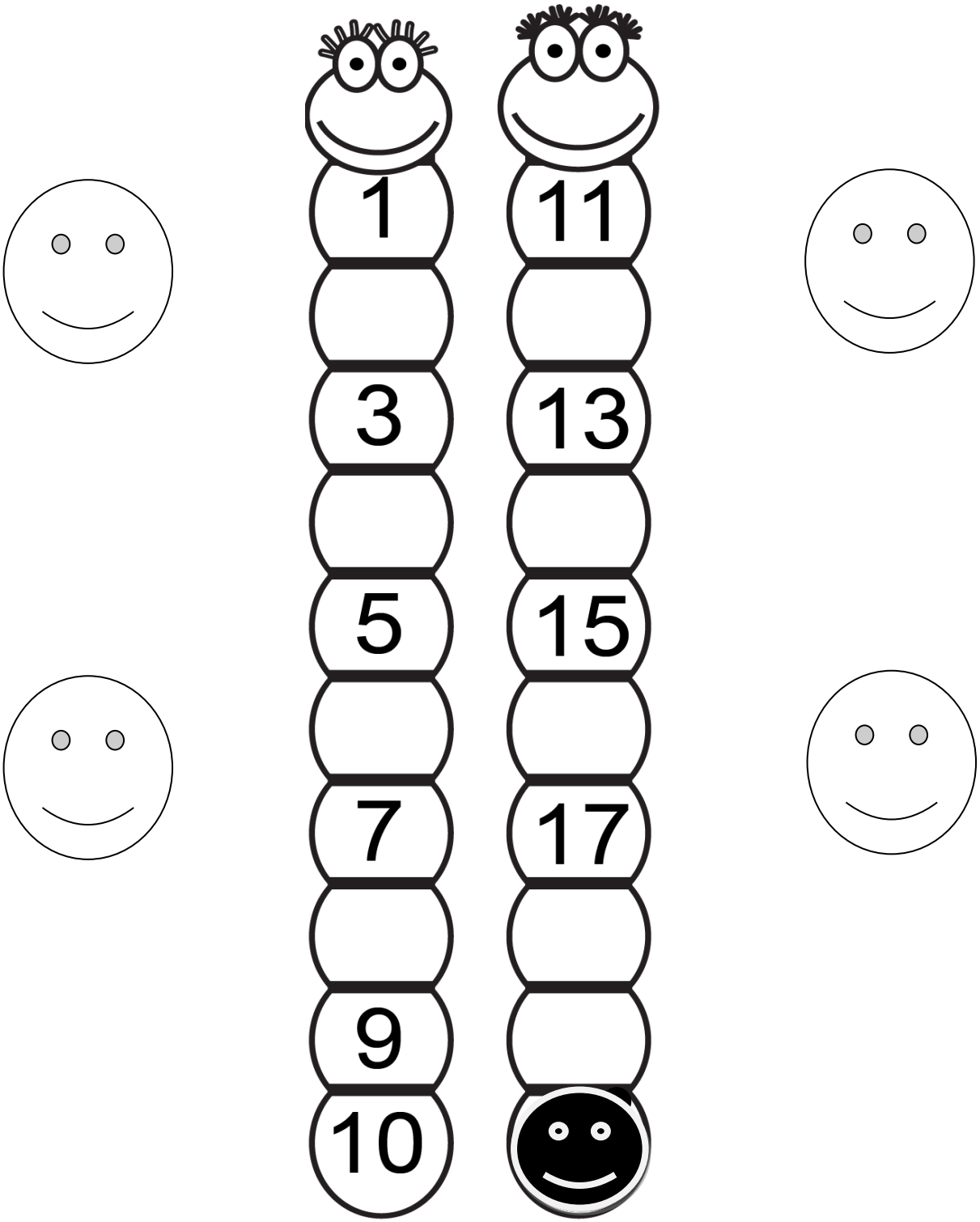

Write the missing numbers (1 – 19).

Q3: Count and circle the correct number.

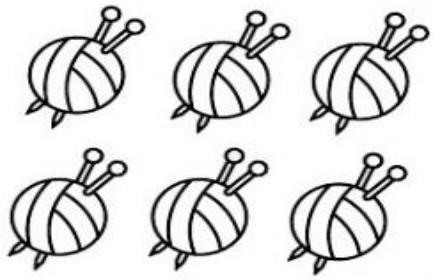 3 6 9	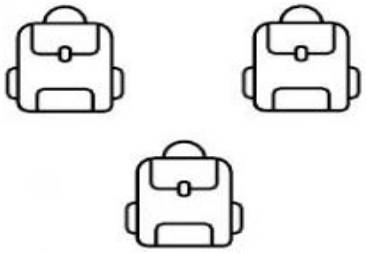 4 5 3
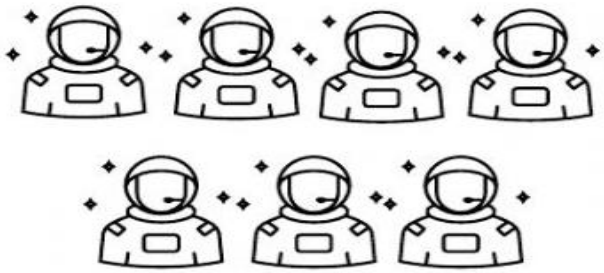 7 4 8	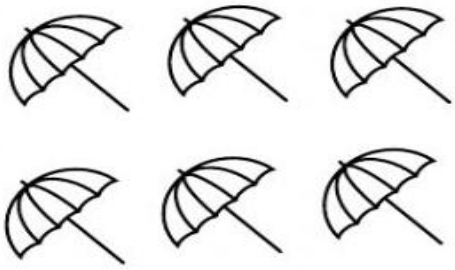 3 6 9
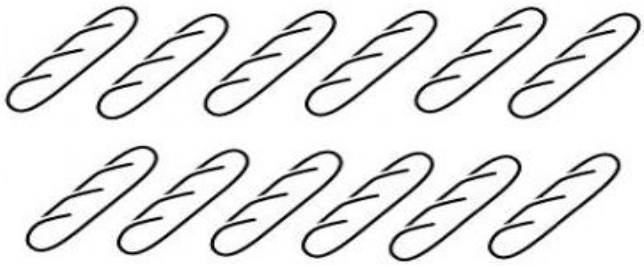 2 12 5	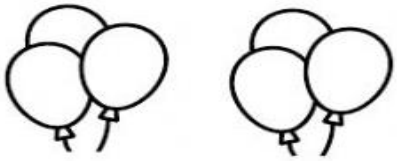 1 6 2

Q4:

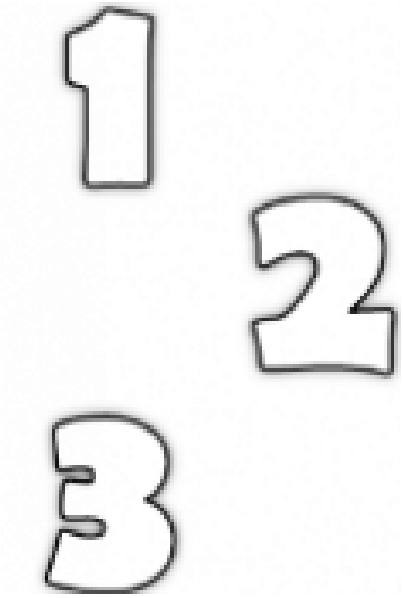

Color the numbers and match.

three

one

two

Q5:

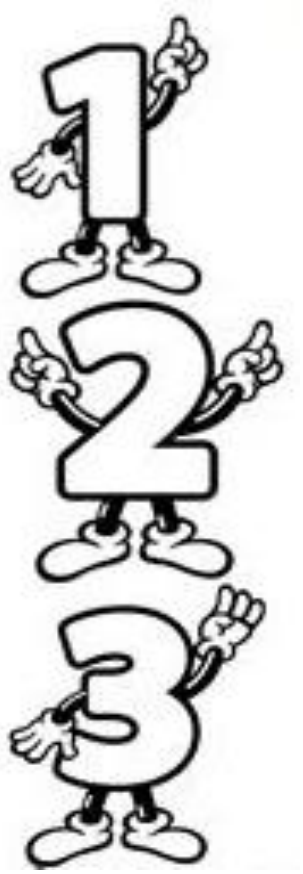

Color the numbers and match.

two

one

three

Q6:

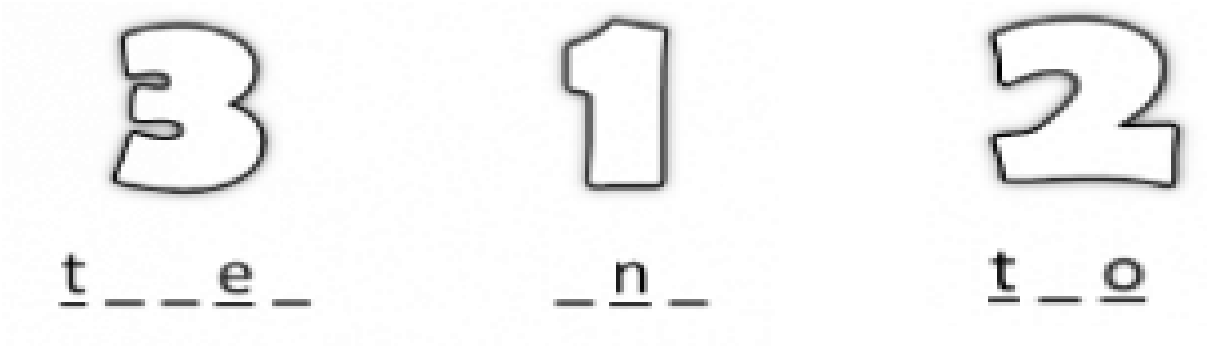

Color the numbers and write the missing letters.

Q7:

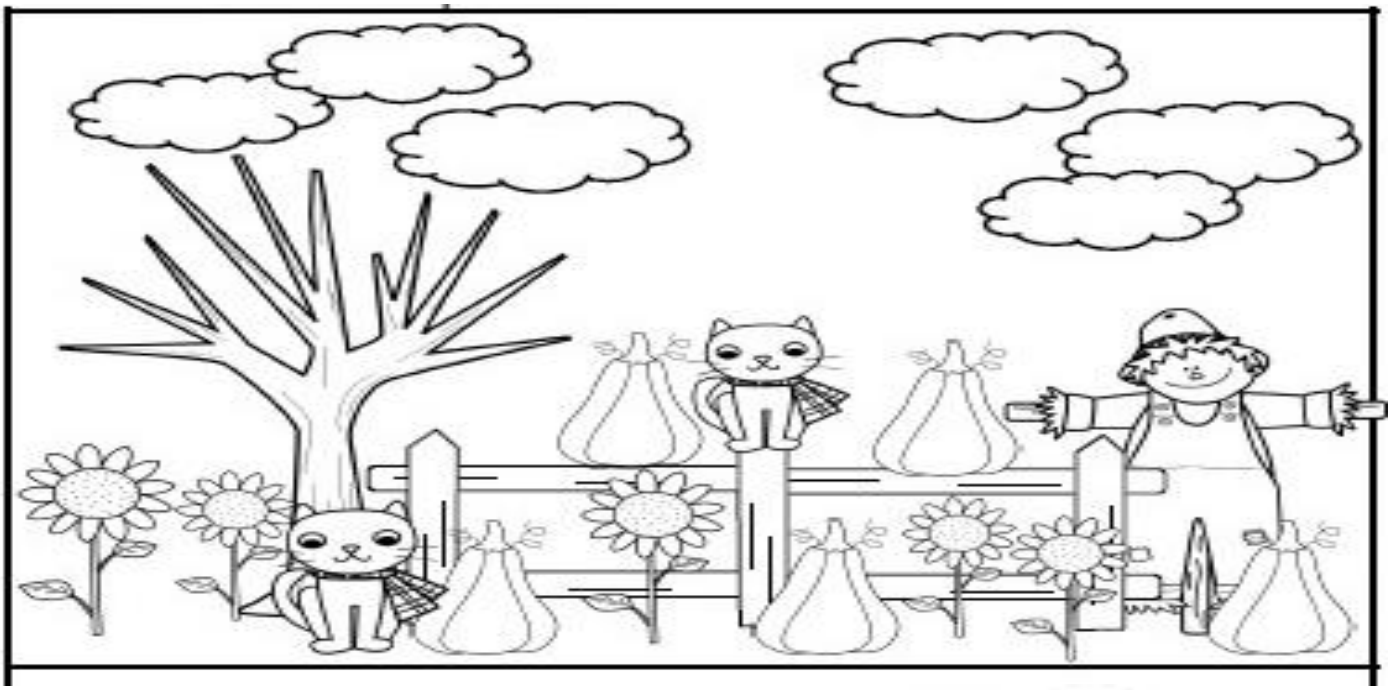

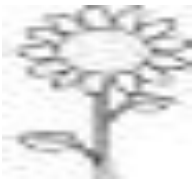

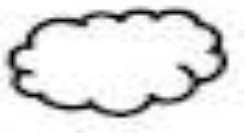

Count the sunflowers and clouds. Write the correct number for each object.

Q8:

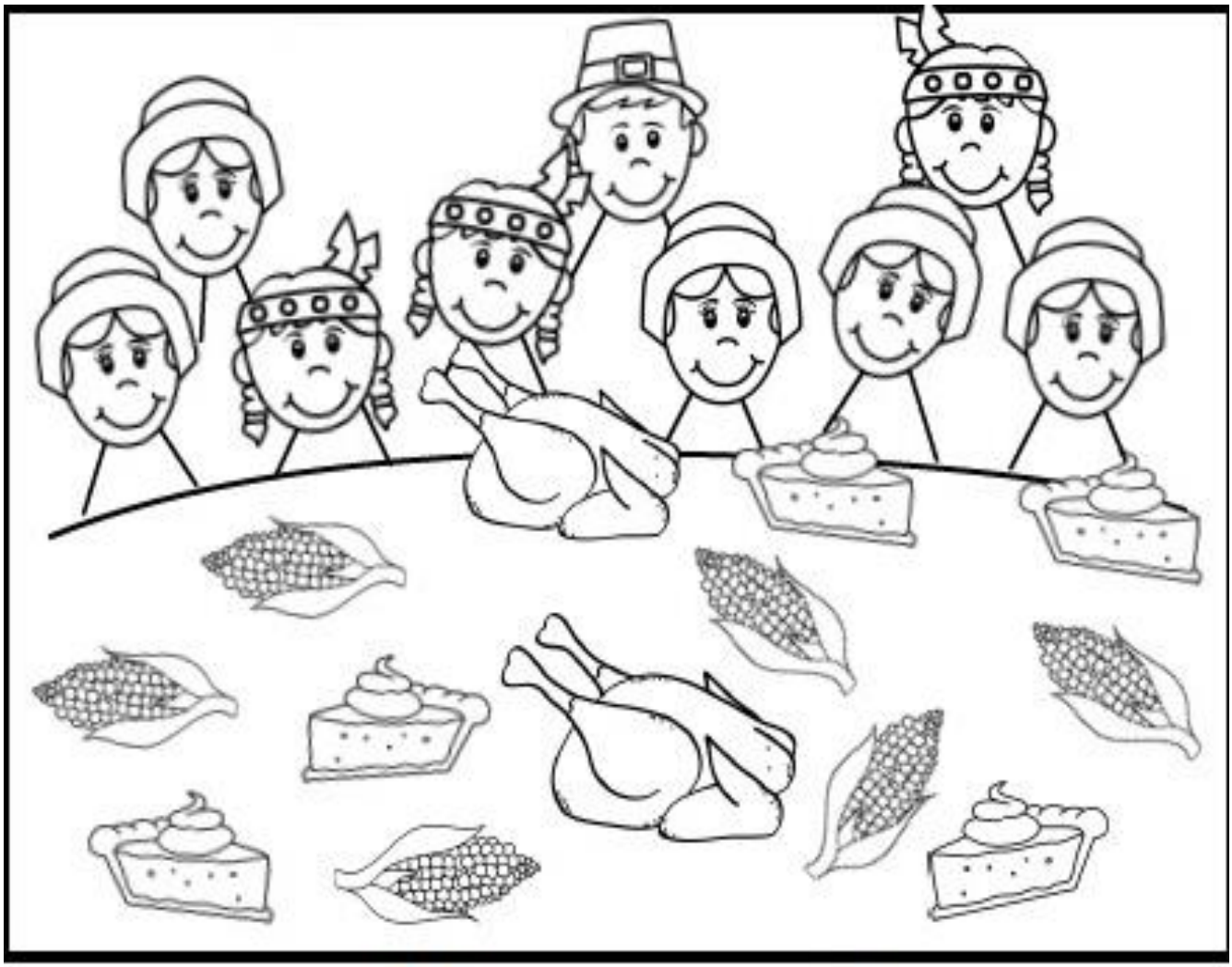

Count the pictures. Write the correct number for each picture.

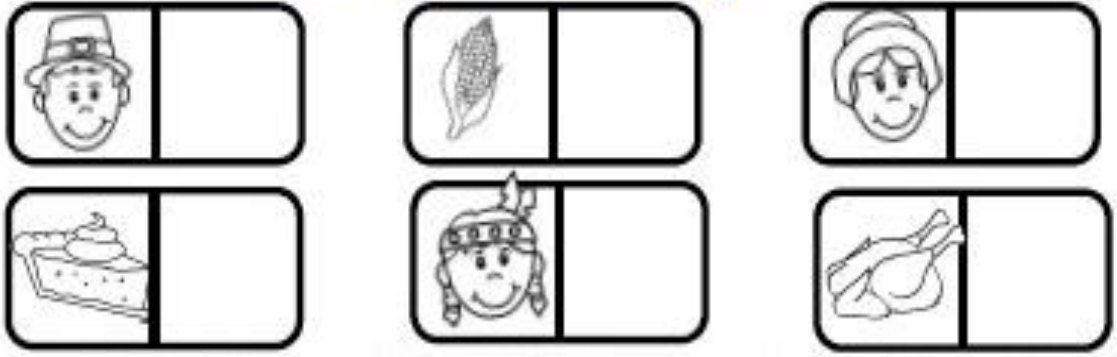

How many?